Exit tickets week of 3.13

Monday:

II. Find the arc length AND sector area of each given diagram. Must show work!

7.)

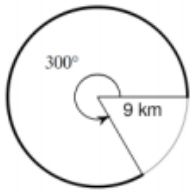

8.)

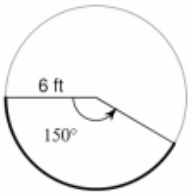

Tuesday:

I. Find the measure of the specified arc. Must show work!

1.)

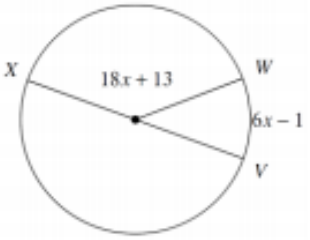

Find arc WV.

2.)

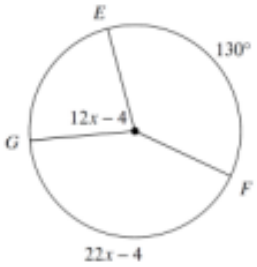

Find arc GE.

Wednesday:

13.)

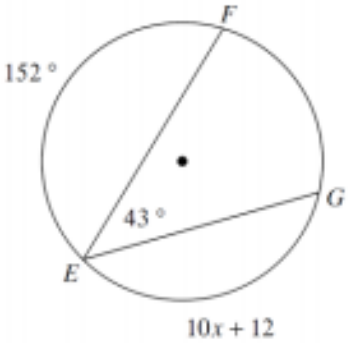

Find arc EG.

14.)

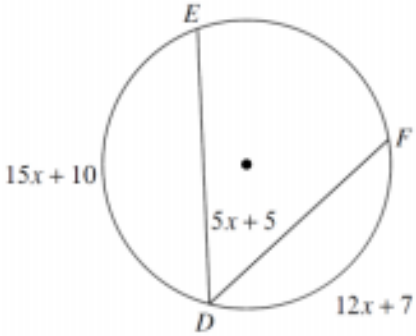

Find angle D.

Thursday:

Identify center and radius of circle:

$$(x-3)^2+(y+2)^2=144$$